1 More or Less
Challenge Cards

1. Which number is 1 more than 45?

54 55 46

2. Which number is 1 less than 87?

86 88 78

3. Which number is 1 more than 19?

18 20 191

REGENT STUDIES
Focused education on life's walk!
www.regentstudies.com

1 More or Less Challenge Cards

4. Which number is 1 less than 50?

51 59 49

1 More or Less Challenge Cards

5. Which number is 1 more than 35?

36 34 25

1 More or Less Challenge Cards

6. Which number is 1 less than 62?

52 61 53

1 More or Less Challenge Cards

7. Which number is 1 more than 74?

73 84 75

REGENT STUDIES
Focused education on life's walk!
www.regentstudies.com

8. Which number is 1 less than 99?

89 98 97

9. Which number is 1 more than 67?

68 67 66

10. Which number is 1 less than 12?

13 11 2

11. Which number is 1 more than 80?

90 18 81

REGENT STUDIES
Focused education on life's walk!
www.regentstudies.com

Answers

1. 46
2. 86
3. 20
4. 49
5. 36
6. 61
7. 75
8. 98
9. 68
10. 11
11. 81

REGENT STUDIES
Focused education on life's walk!
www.regentstudies.com